TEN FRAME WORKSHEET

Name: _____ **Date:** _____

Instructions: Given below are some incomplete ten-frames. Fill the ten frames by drawing the same entities as given. Calculate how many more entities need to be added to make it 10. One is done for you

1.

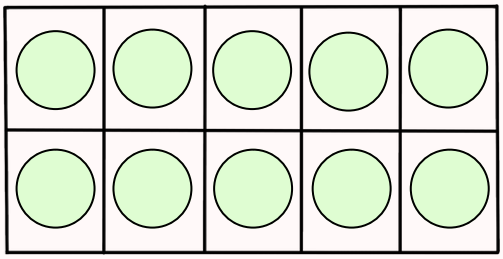

6 + 4 = 10

2.

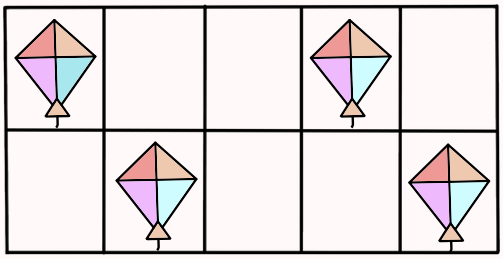

4 + _____ = 10

3.

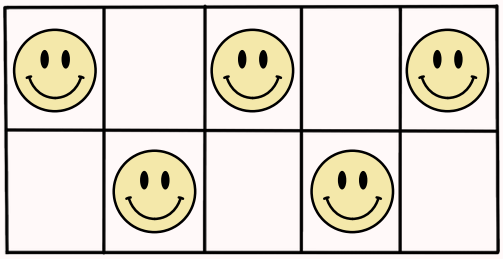

5 + _____ = 10

4.

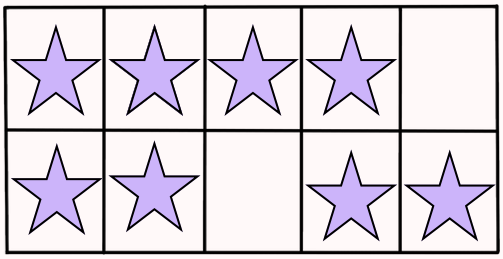

8 + _____ = 10

5.

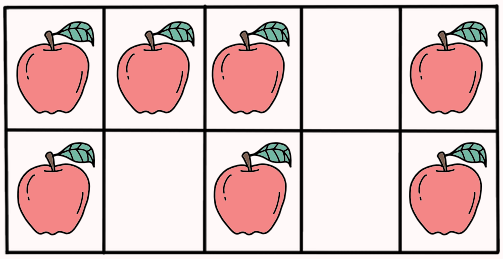

7 + _____ = 10

6.

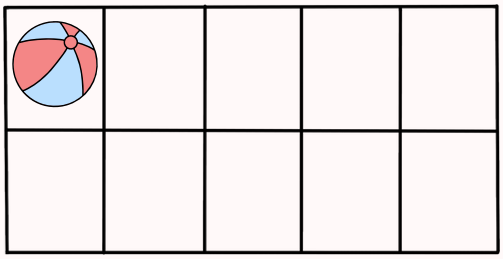

1 + _____ = 10

7.

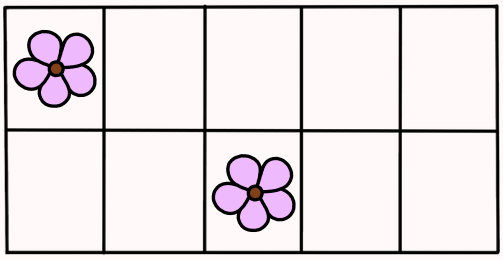

2 + _____ = 10

8.

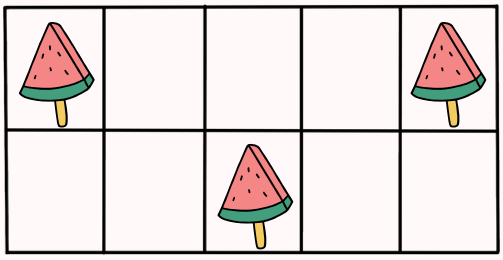

3 + _____ = 10

©www.numberdyslexia.com

TEN FRAME WORKSHEET

Name: _____ **Date:** _____

Instructions: Given below are some ten frames along with some entities. Count and add the number of entities in both the ten frames. Then represent your answer using ten frame only. One is done or you.

1. 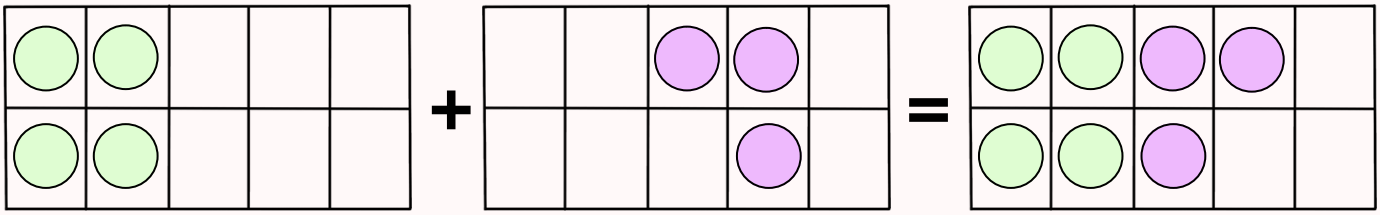

2. 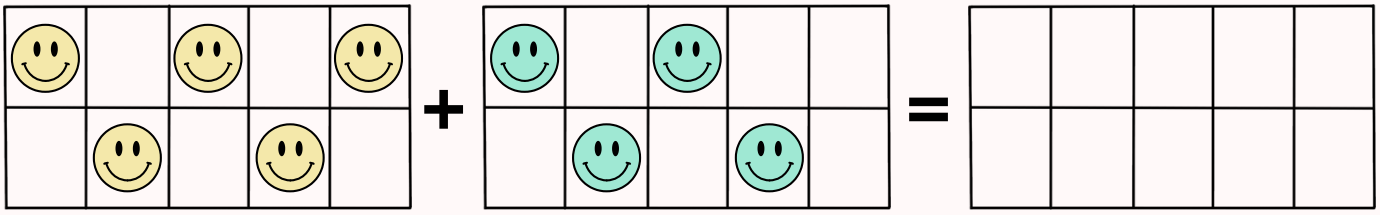

3. 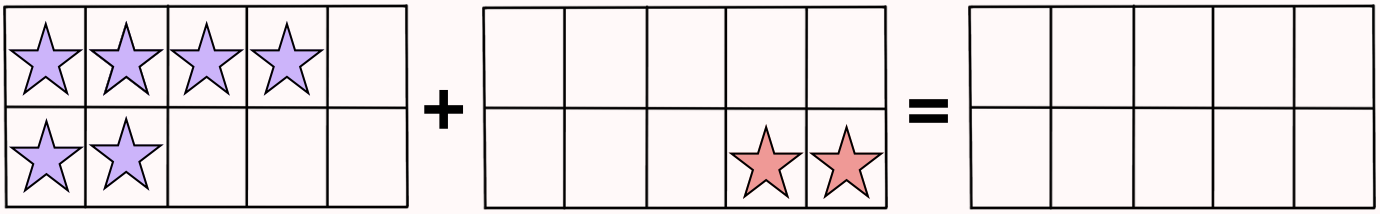

4. 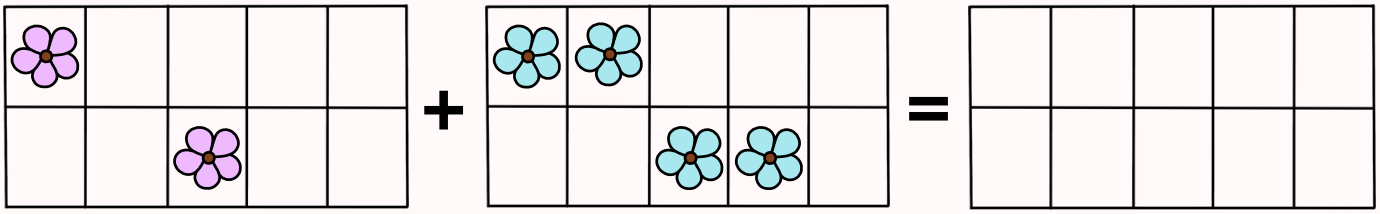

5. 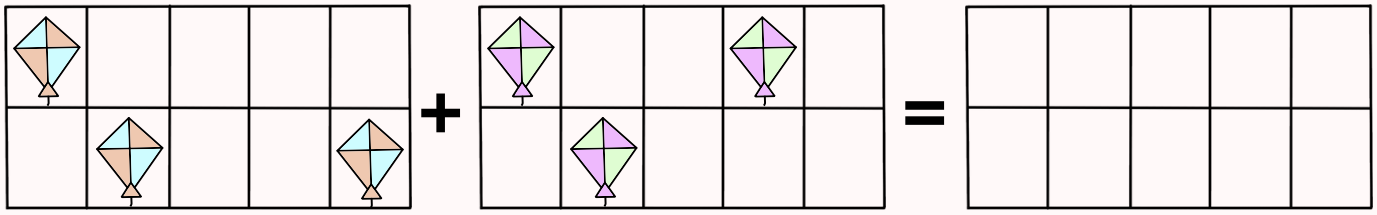

6. 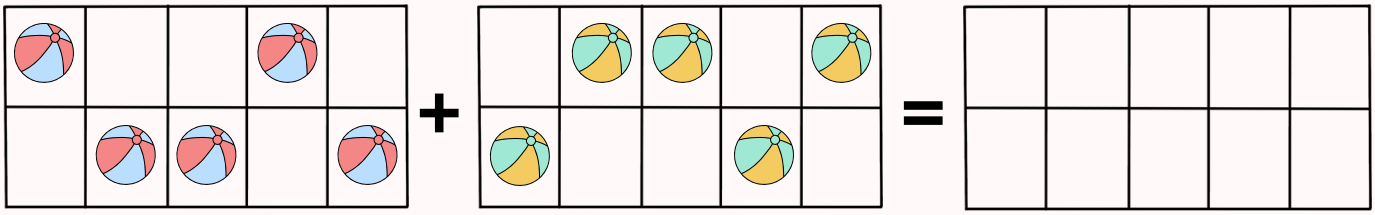

©www.numberdyslexia.com

TEN FRAME WORKSHEET

Name: _____ **Date:** _____

Instructions: Given below are some ten frames in column A and column B. Match the ten-frame from column A to column B with the same number of entities. One is done or you.

Column A

1.
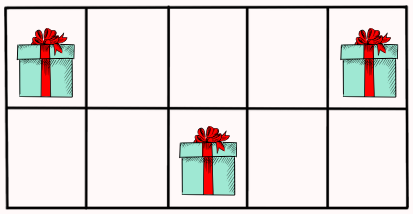

2.
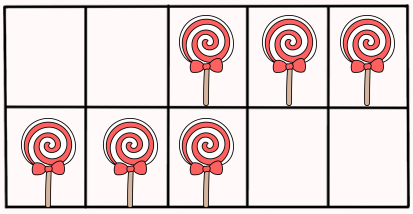

3.
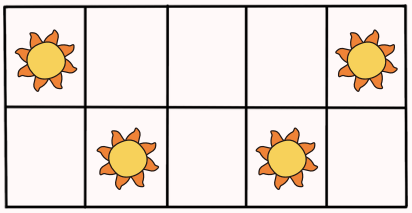

4.
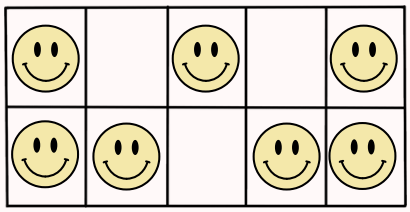

5.
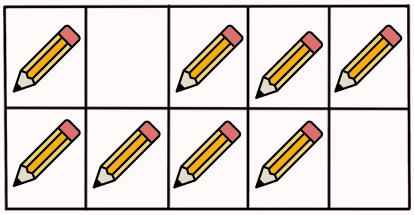

6.
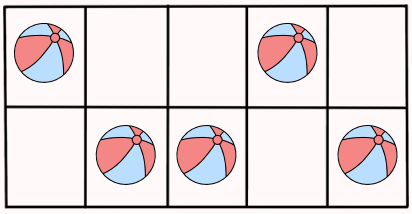

Column B

1.
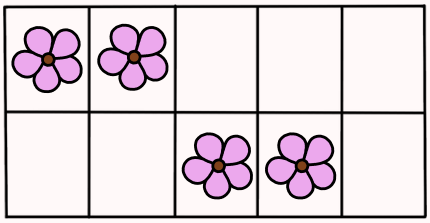

2.
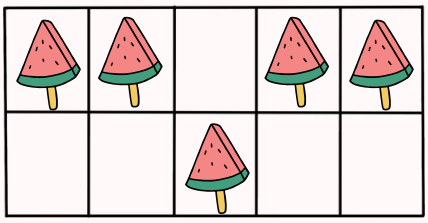

3.
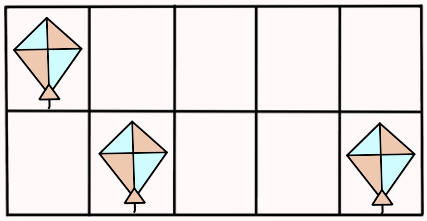

4.
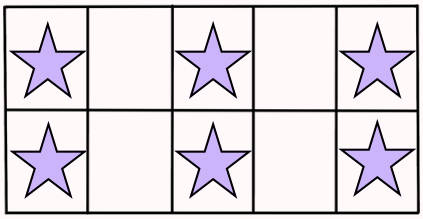

5.
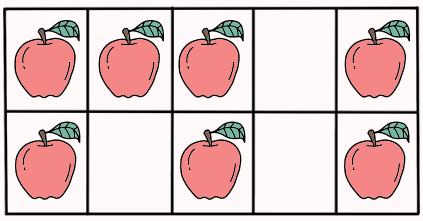

6.
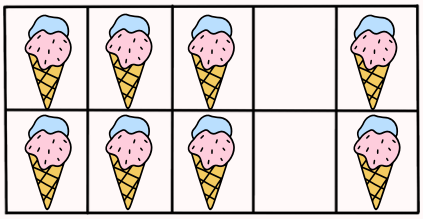

©www.numberdyslexia.com

TEN FRAME WORKSHEET

Name: _____ **Date:** _____

Instructions: Given below are some ten-frames. Fill the ten frames by drawing the same number of entities as given. One is done for you

1.

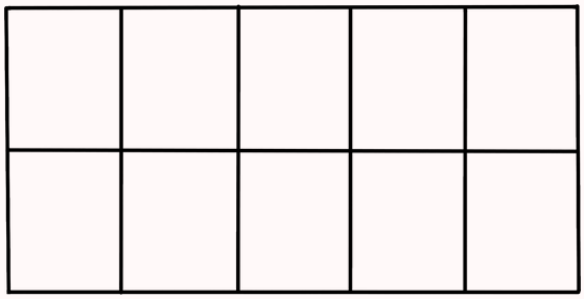

Draw 5 stars

2.

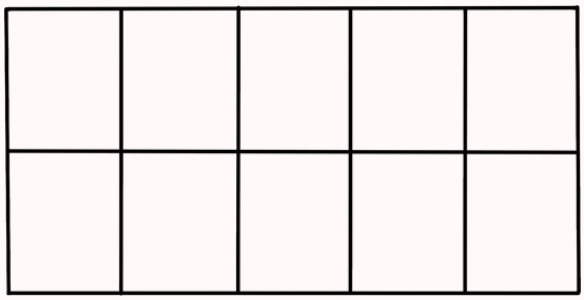

Draw 6 Kites

3.

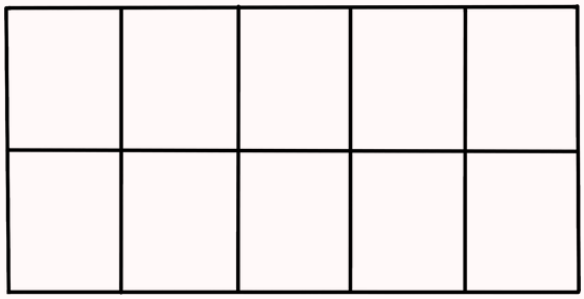

Draw 4 Balls

4.

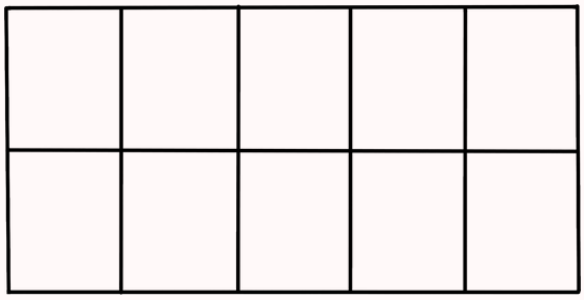

Draw 7 Flowers

5.

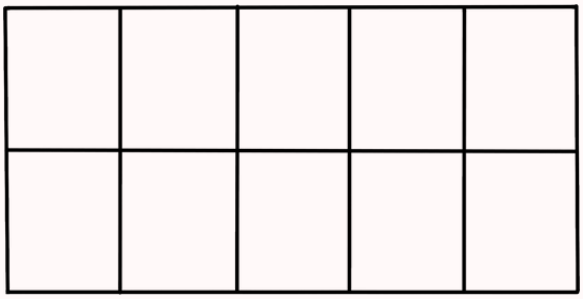

Draw 8 pencils

6.

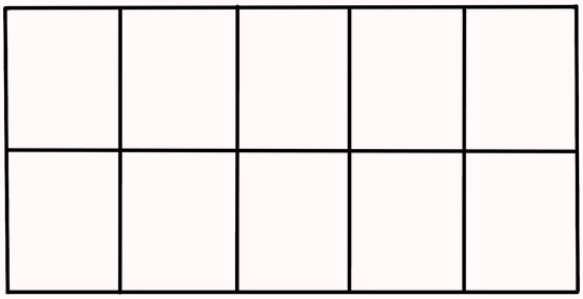

Draw 2 sun

7.

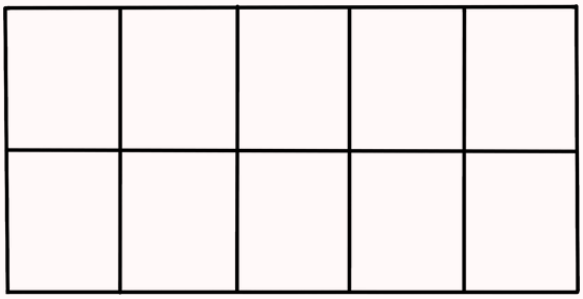

Draw 9 Apples

8.

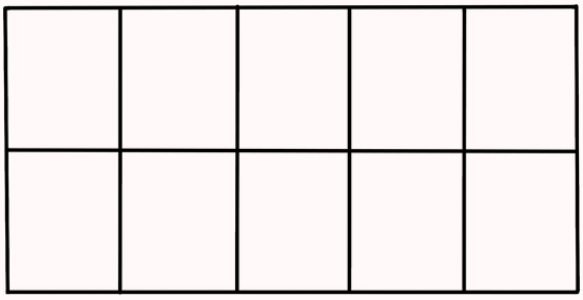

Draw 3 Candies

©www.numberdyslexia.com